Learning Resources®

Summer Brain Gain Activities
Colorful Fish Counting!

Circle the correct number of fishes you see in each group.

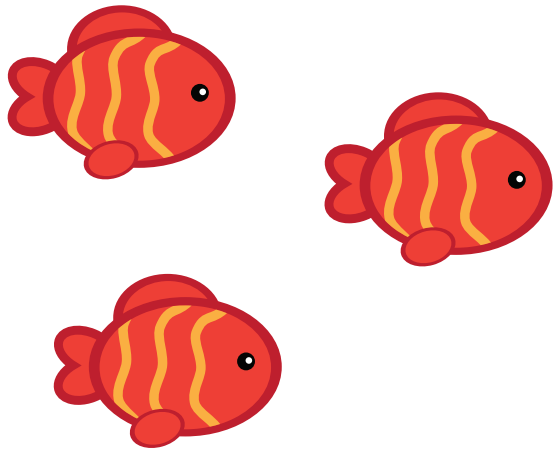

3 1 2 4

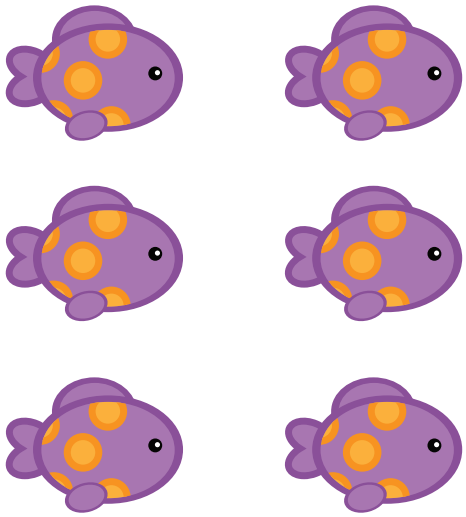

7 5 6 4

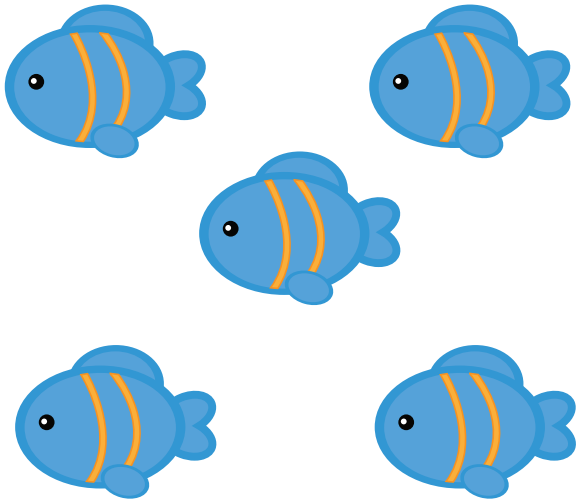

4 6 5 2

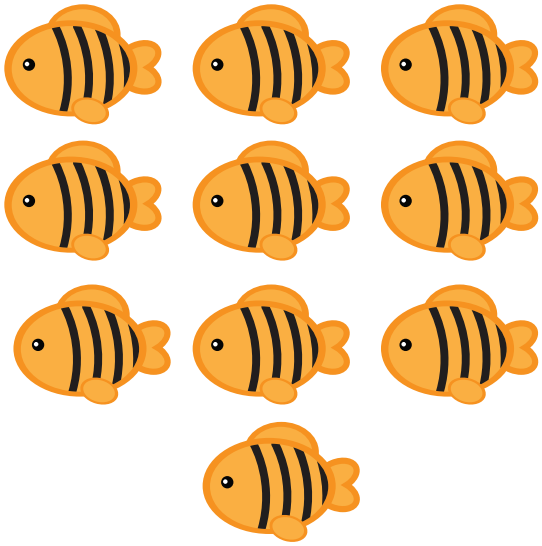

7 6 8 3